Practice and Apply

Name each geometric figure. Use symbols where possible.

5. 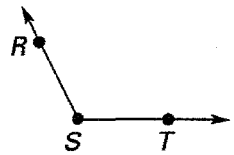

6. 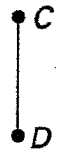

7. 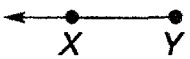

8. 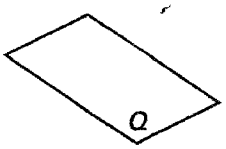

9. 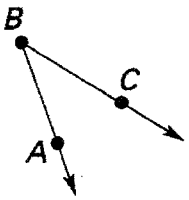

10. 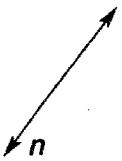

11. 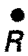

12. 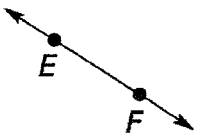

13. 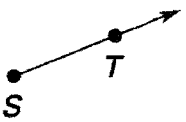

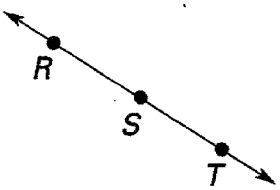

Use this figure to answer Exercises 14–16.

14. Name the line in three different ways.

15. Name three line segments.

16. Name four rays.

17.

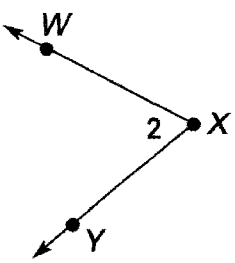

How many different ways are there to name this angle? Write the names.

Open Ended